# READING A TOPOGRAPHIC MAP – B*

**PART 1** **Match each image below with the appropriate word description.**

1._____ Gentle slope on all sides.

2._____ Round hill with two peaks.

3._____ Steep south side.

4._____Two peaks, with east side higher.

A.

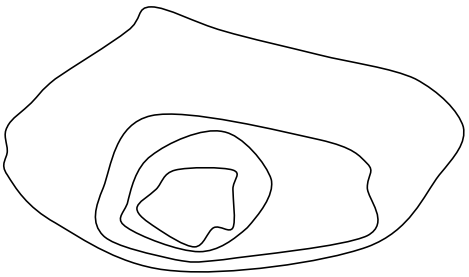

B.

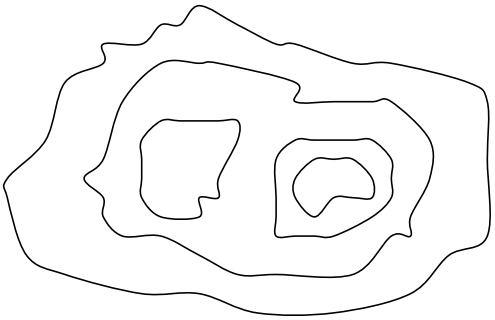

C.

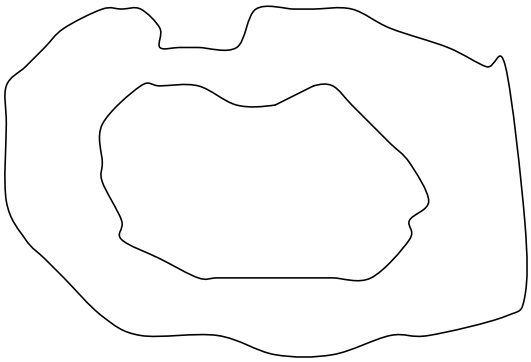

D.

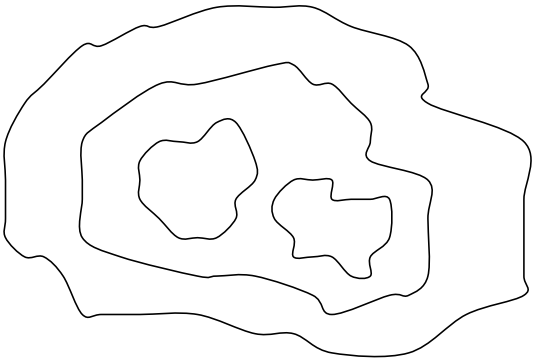

* adapted from *The Language of Maps* – 1983 by Pitman Learning Inc.

# READING A TOPOGRAPHIC MAP – B*

**PART 2. Match each side view image with the appropriate set of contour lines.**

1. _____ 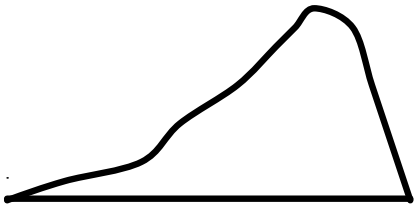

2._____ 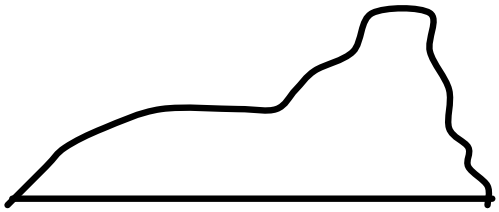

3._____ 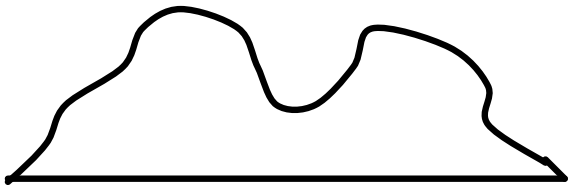

4. _____ 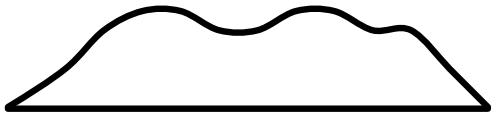

A. 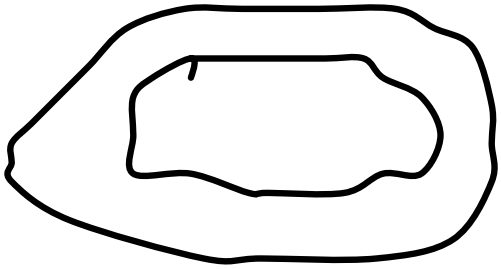

B. 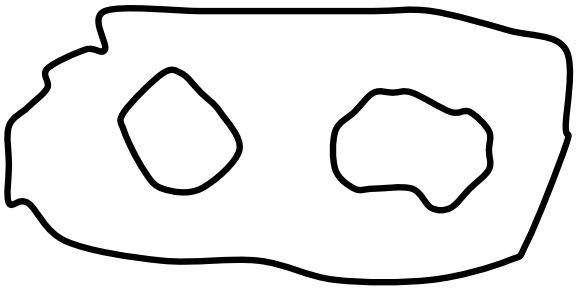

C. 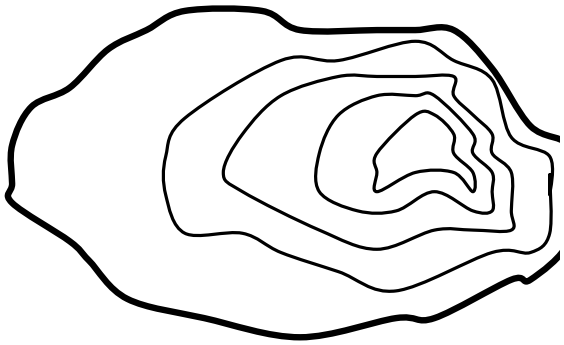

D. 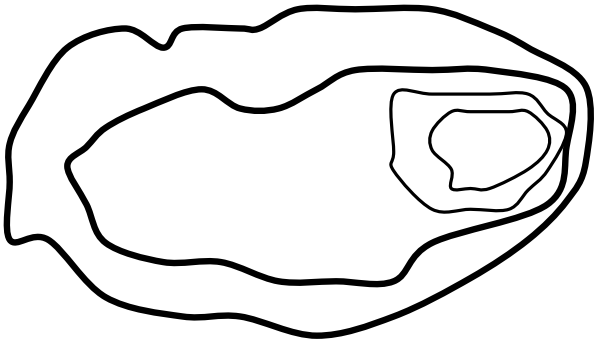

* adapted from *The Language of Maps*, 1983 by Pitman Learning Inc.